Tel de plaatjes en schrijf het aantal twee keer.

1

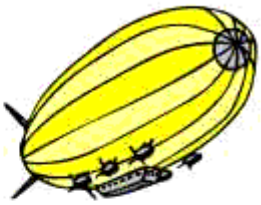

2

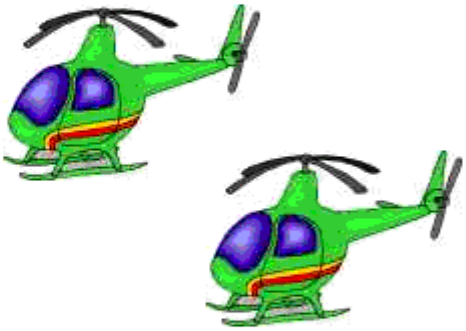

3

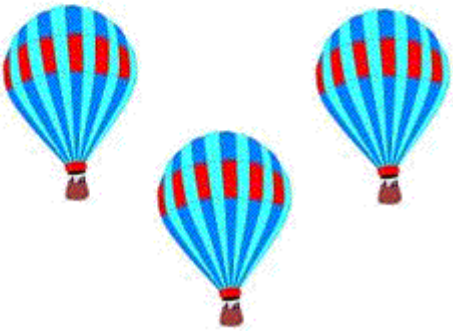

Zet een rondje om het juiste nummer en schrijf het daarna na.

1 2 3 4

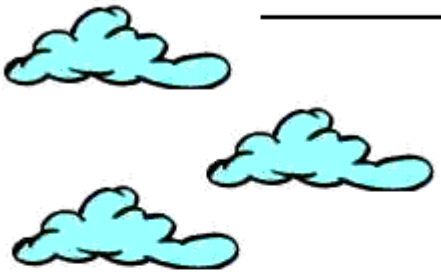

1 2 3 4

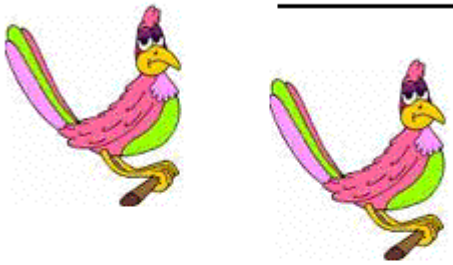

1 2 3 4

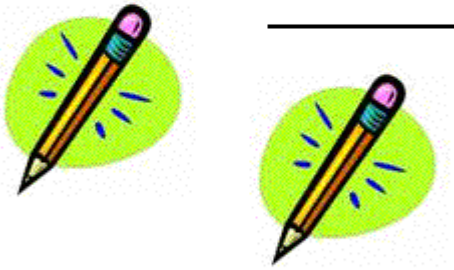

1 2 3 4

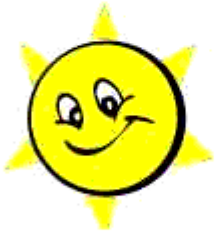

1 2 3 4

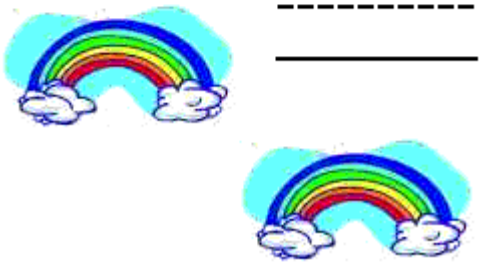

1 2 3 4

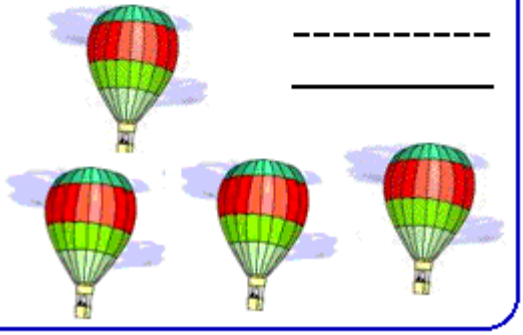

Zet een rondje om het juiste aantal en schrijf het daarna na.

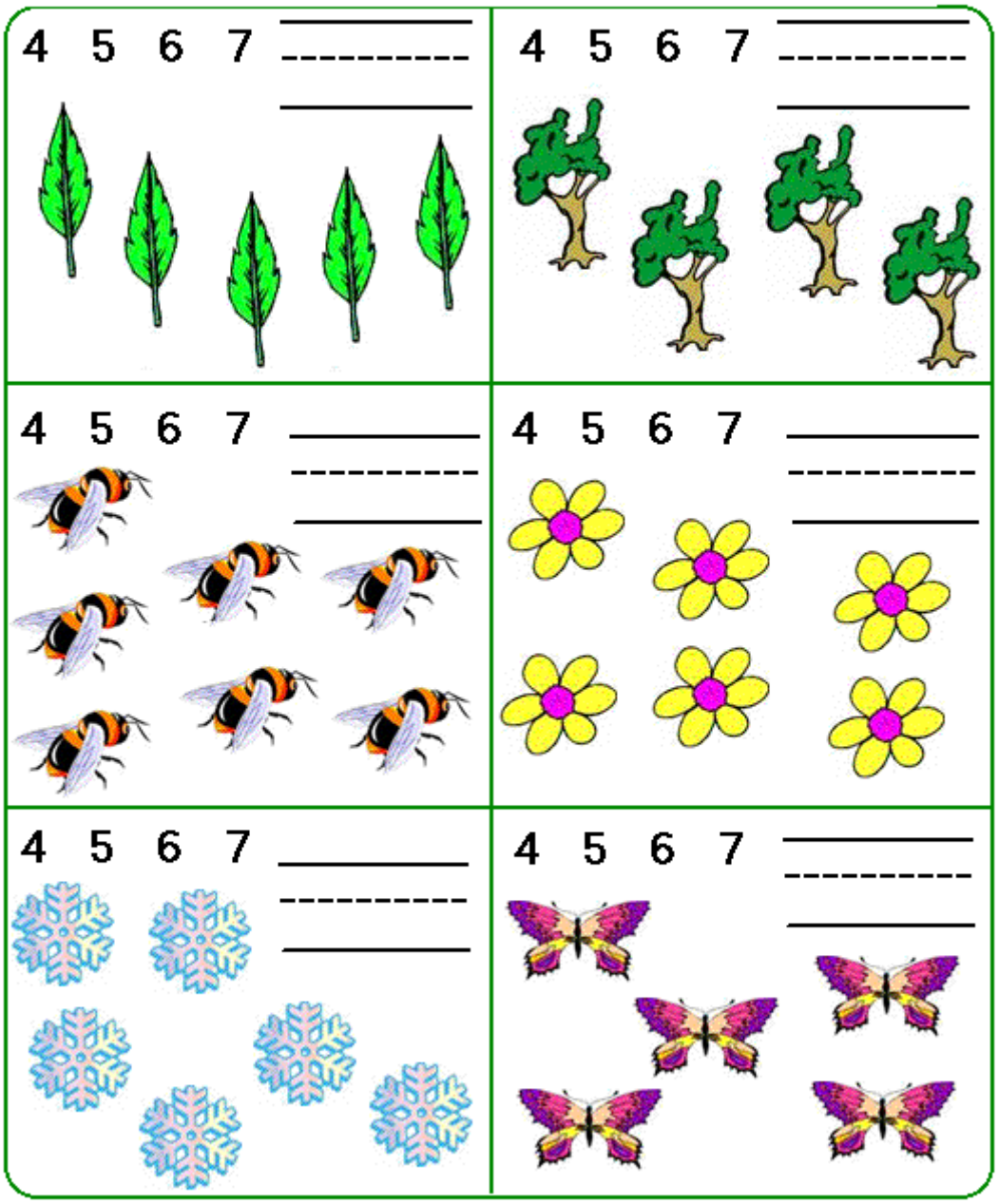

Zet een kringetje om het juiste aantal en schrijf daarna het goede nummer op.

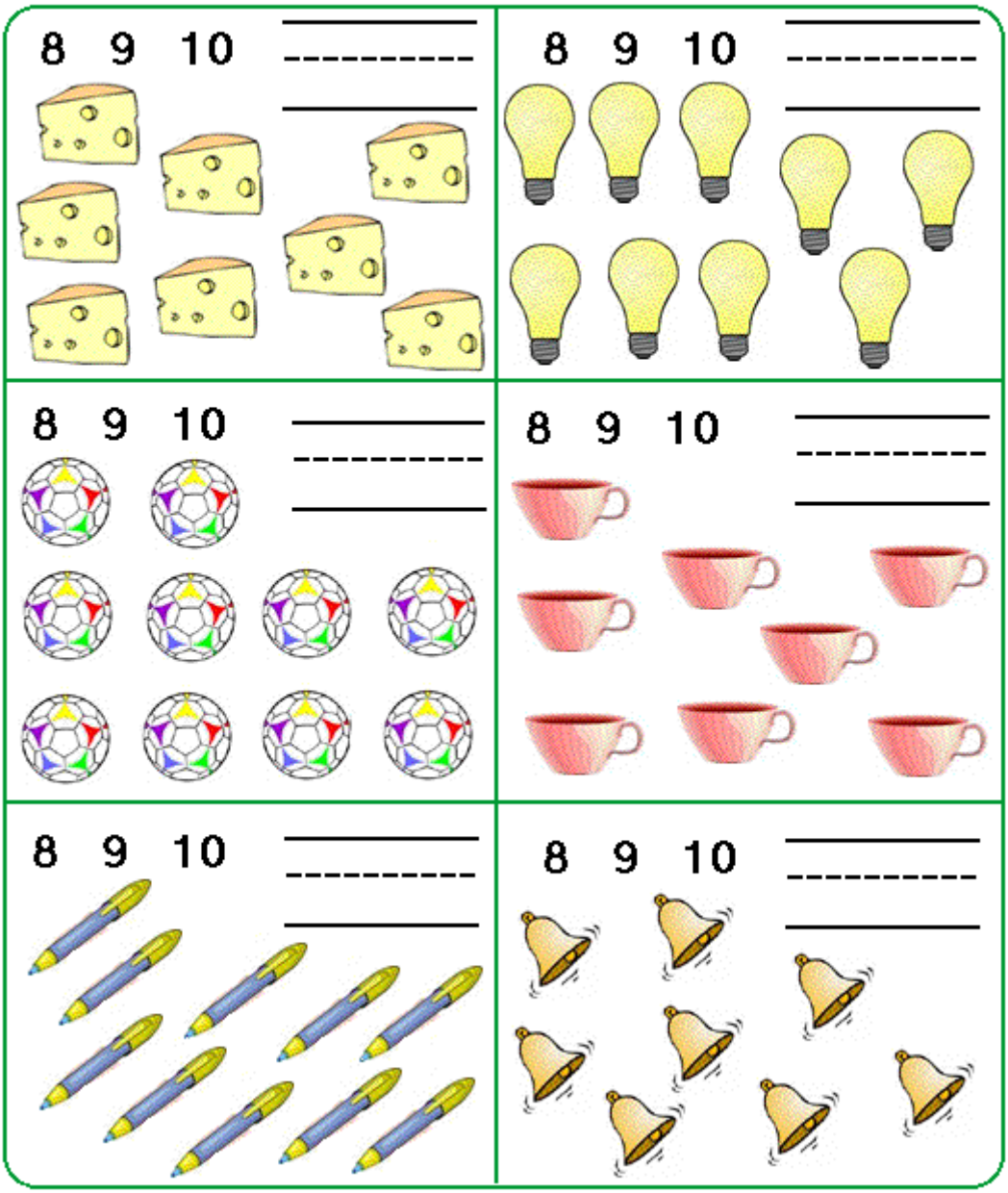

Verdelen in groepen van 2

Telkens 2 bijelkaar

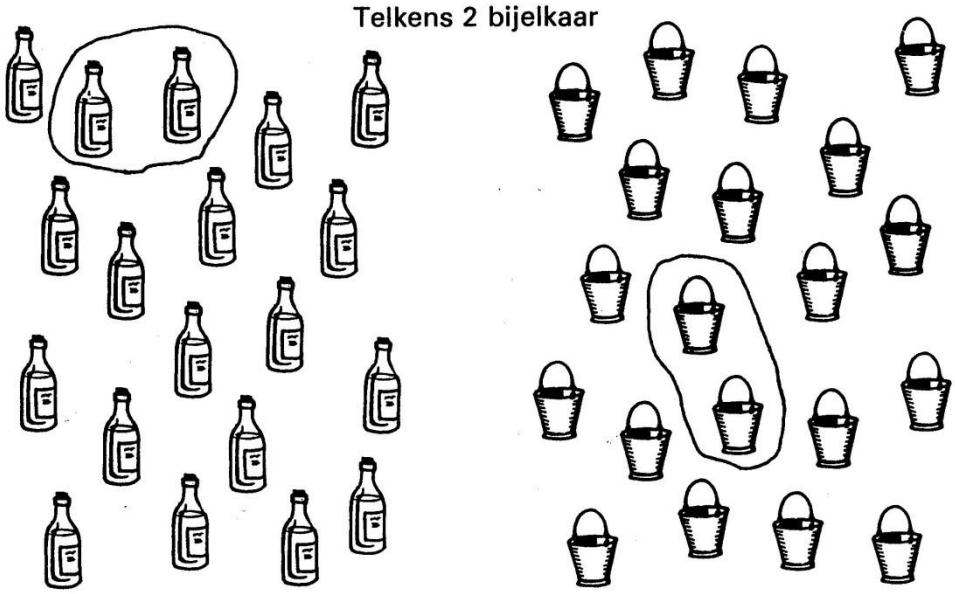

Telkens 2 bijelkaar

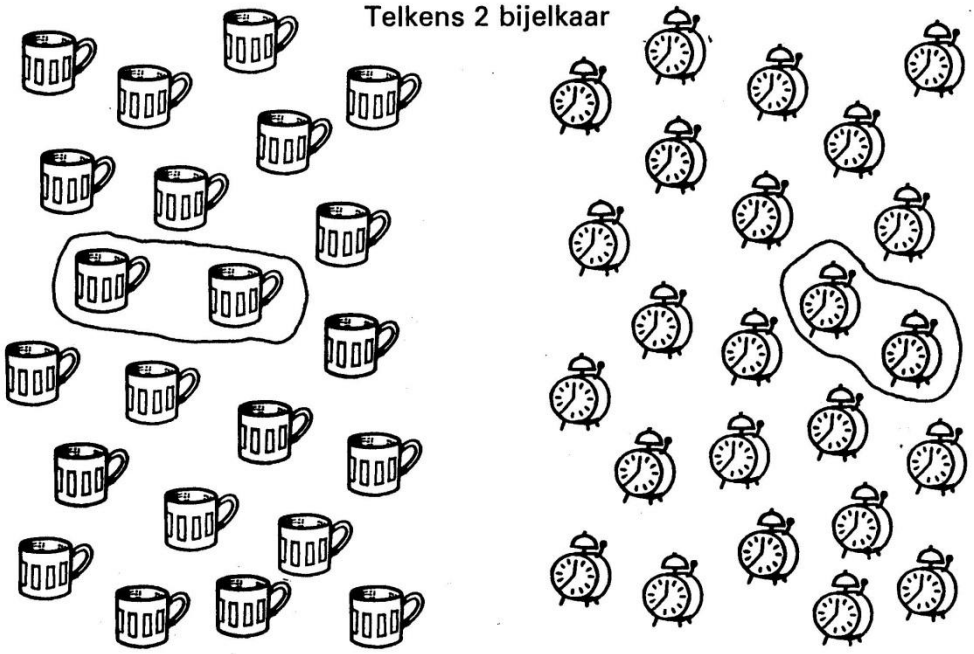